ESPACE

La farandole des monstres

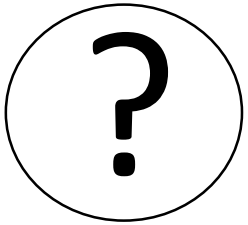

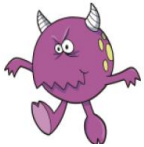
3

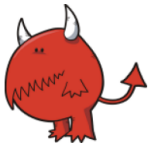
2

A

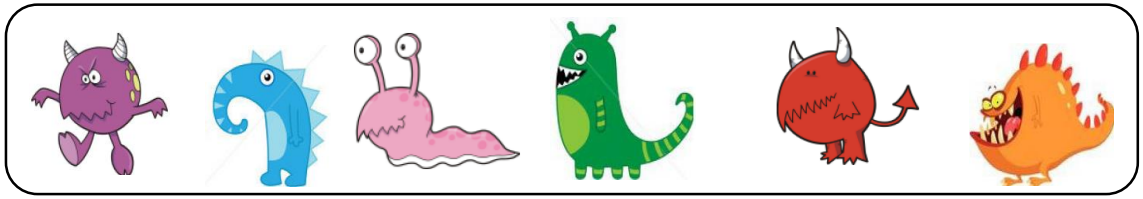

B

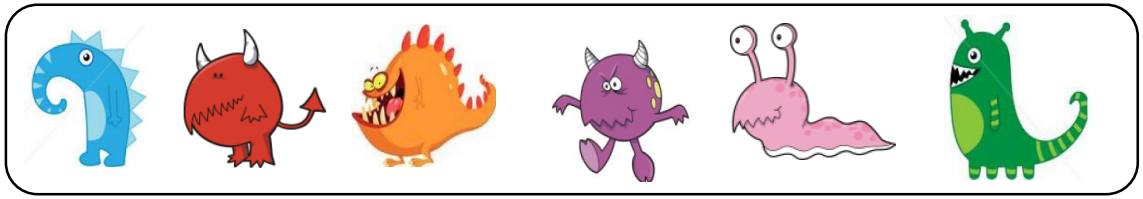

C

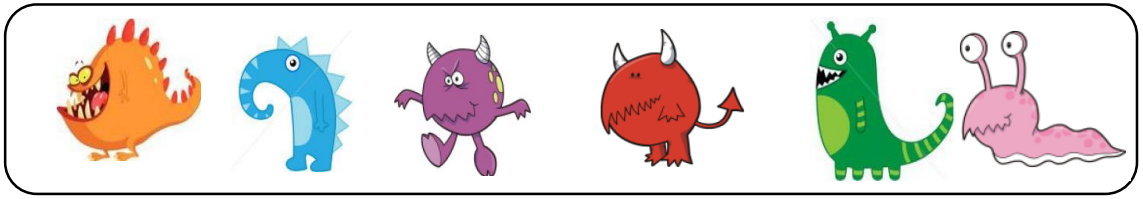

D

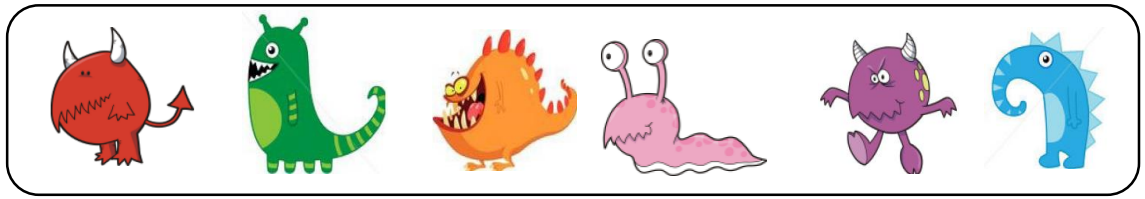

E

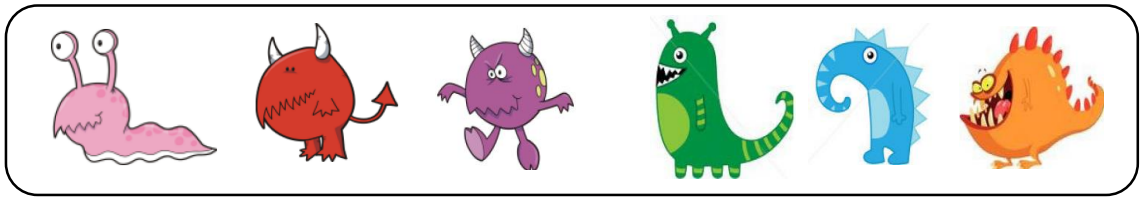

Lamaterdeflo.eklablog.com

ESPACE

La farandole des monstres

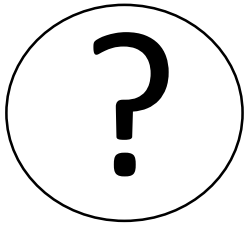

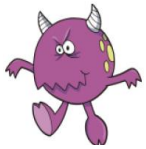
1

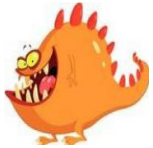
4

A

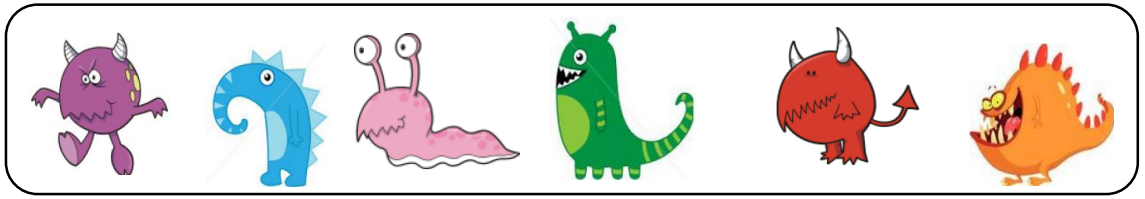

B

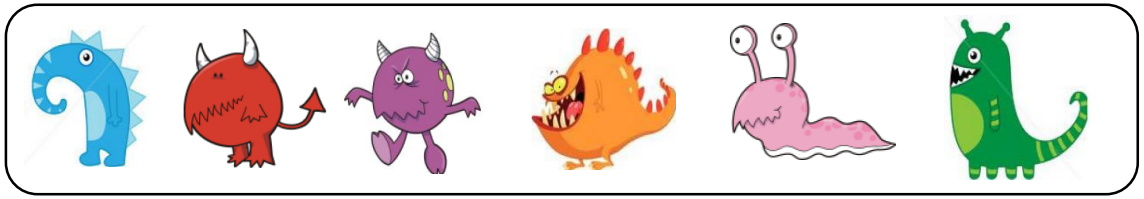

C

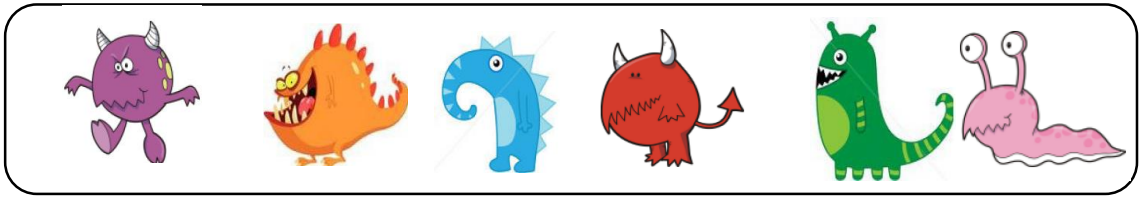

D

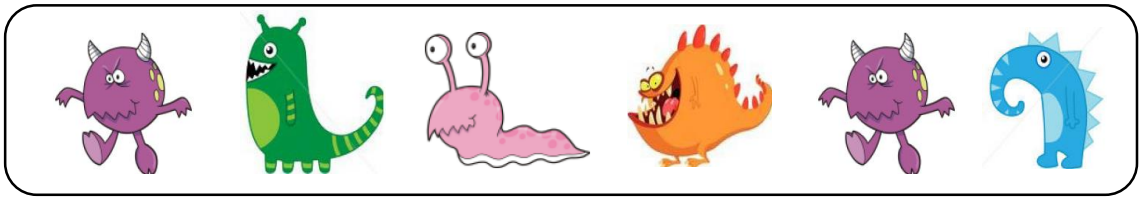

E

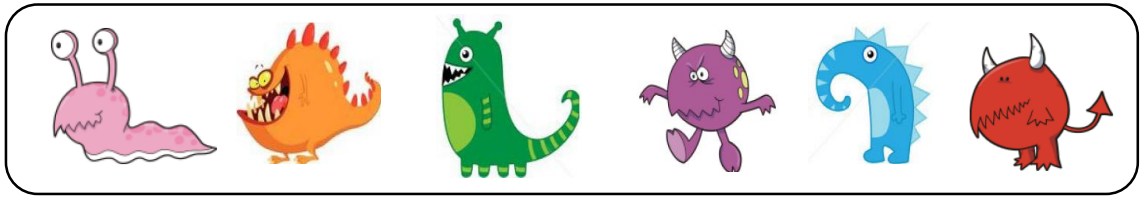

Lamaterdeflo.eklablog.com

ESPACE

La farandole des monstres

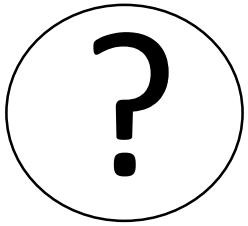

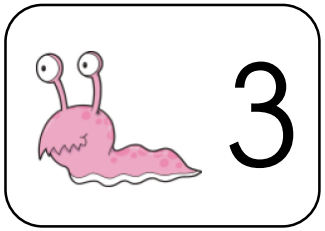

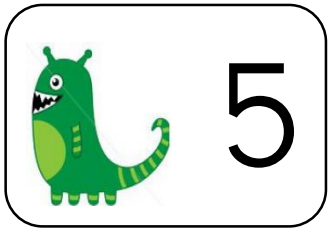

A

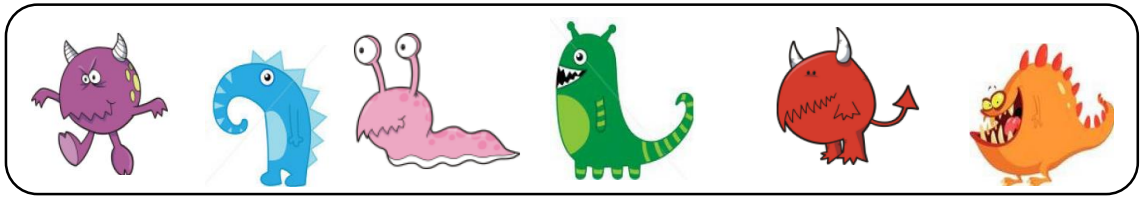

B

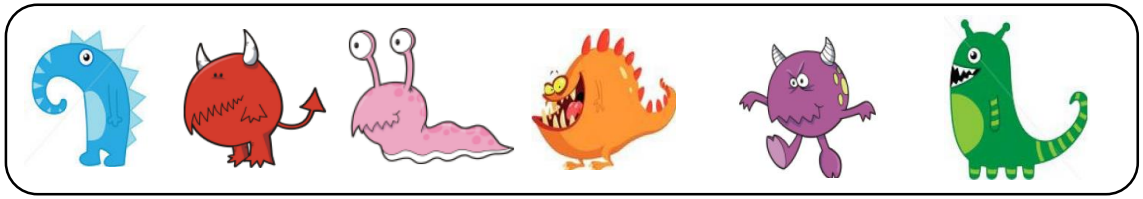

C

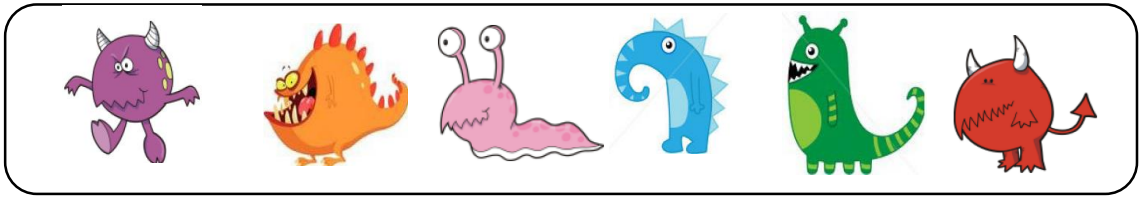

D

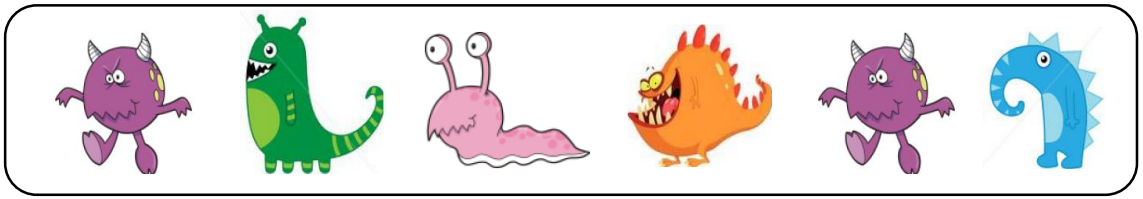

E

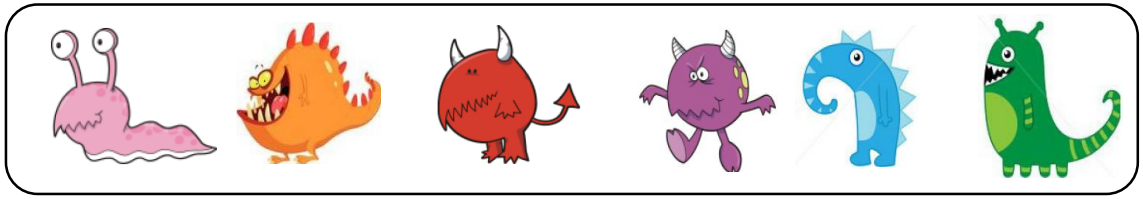

Lamaterdeflo.eklablog.com

ESPACE

La farandole des monstres

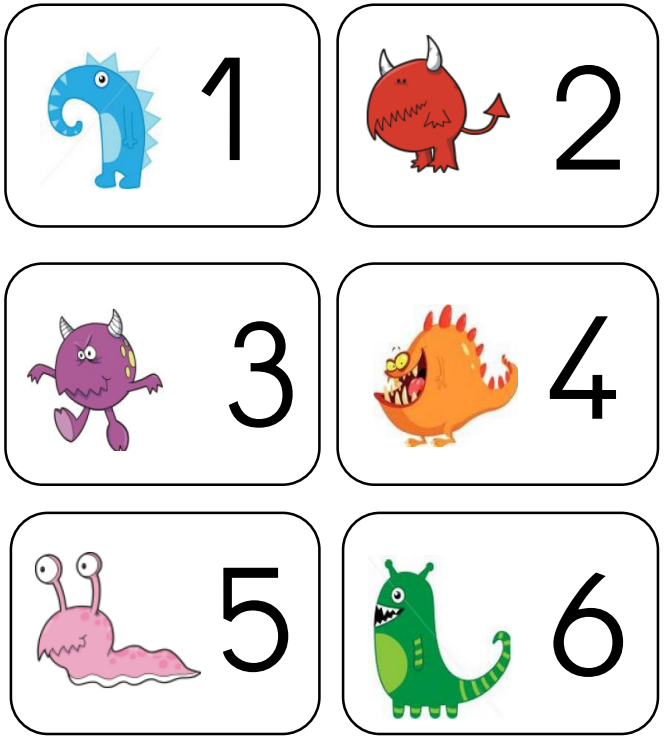

A

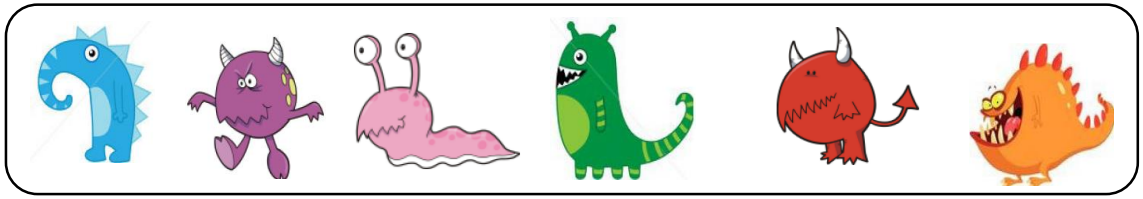

B

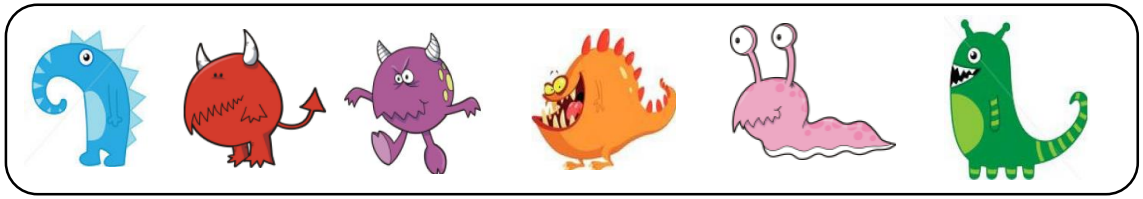

C

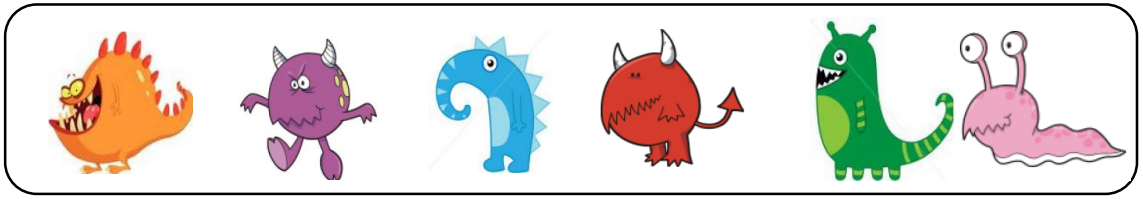

D

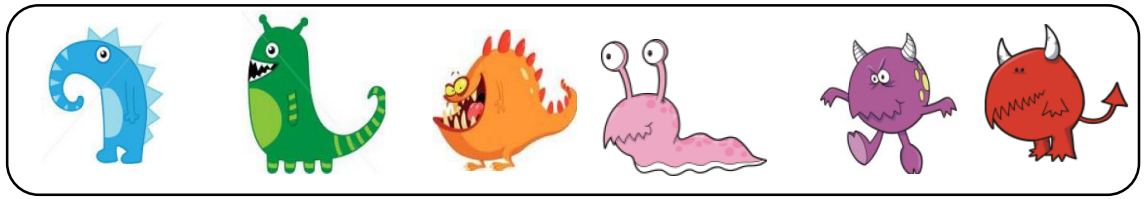

E

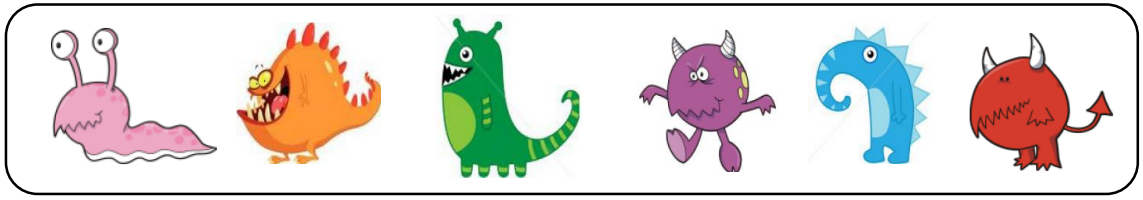

ESPRIT

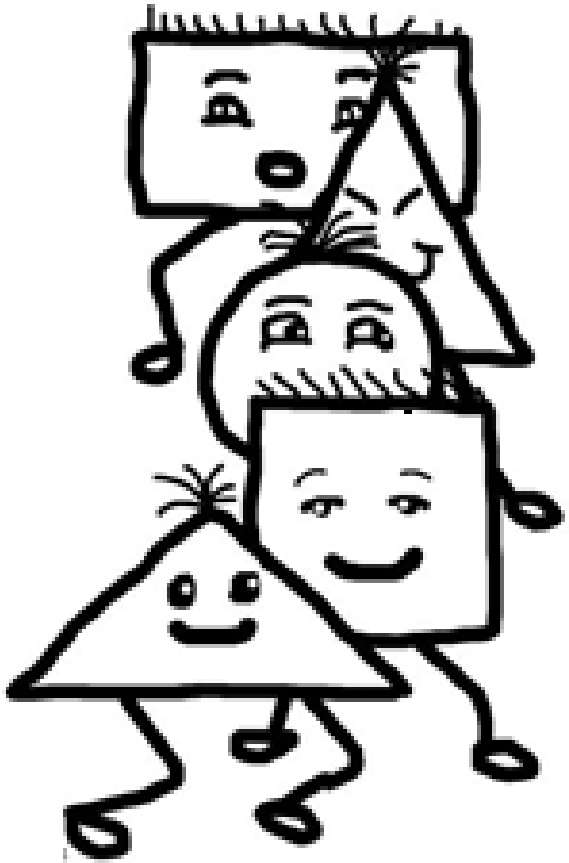

De quelle forme est le monstre en 3ème position dans le rang?

Lamaterdefio.eklablog.com

ESPRIT

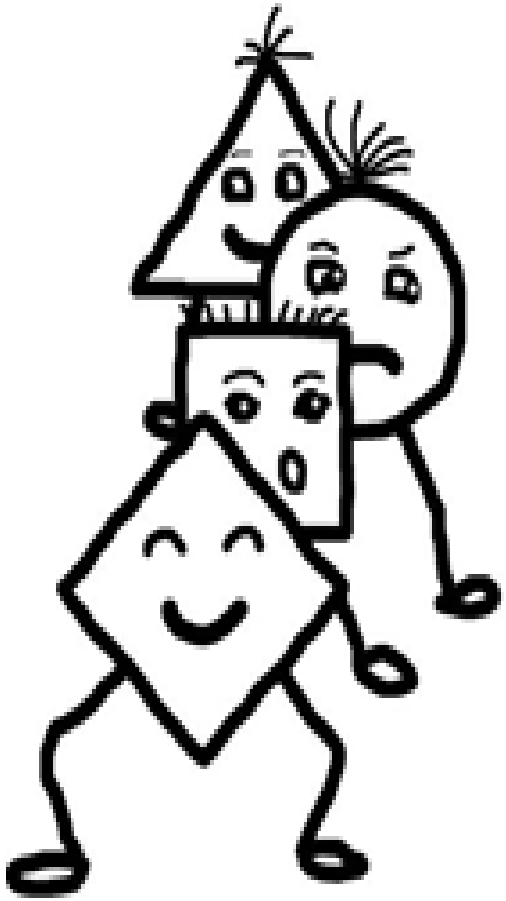

De quelle forme est le monstre en 1ère position dans le rang?

Lamaterdefifo.eklablog.com

ESPRIT

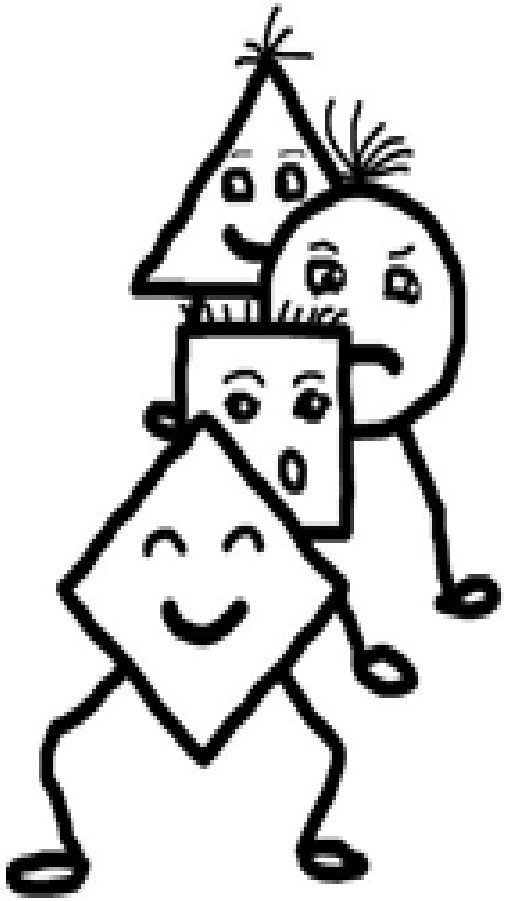

De quelle forme est le monstre en dernière position dans le rang?

Lamaterdeflo.eklablog.com

ESPRIT

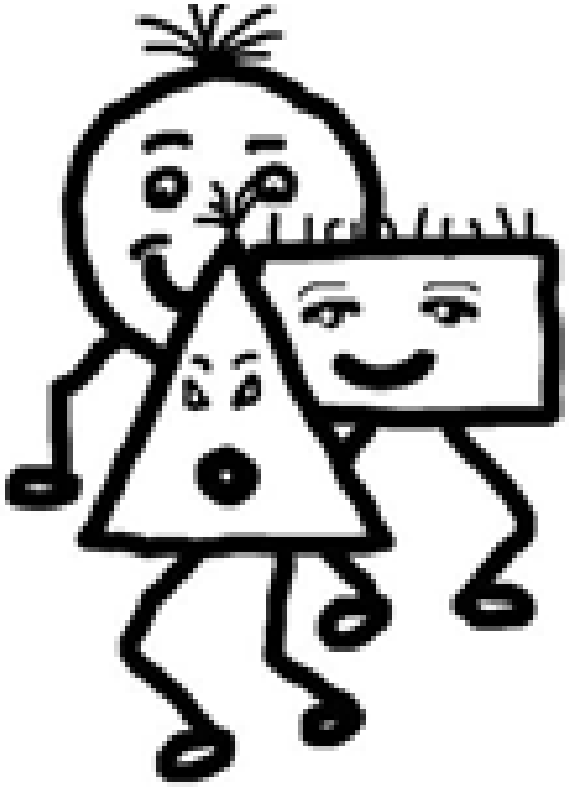

De quelle forme est le monstre au début du rang?

Lamaterdeflo.eklablog.com

ESPRIT

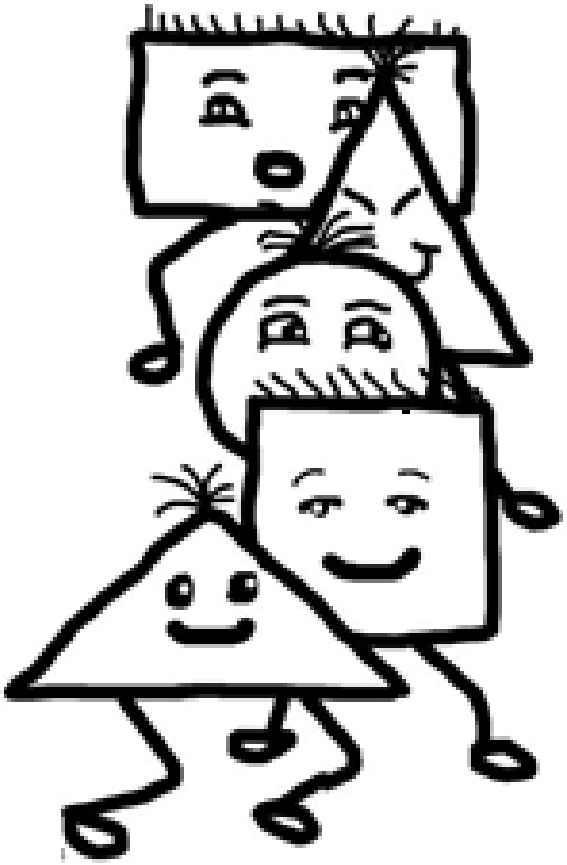

De quelle forme est le monstre en 2nde position dans le rang?

Lamaterdefifo.eklablog.com

ESPACE

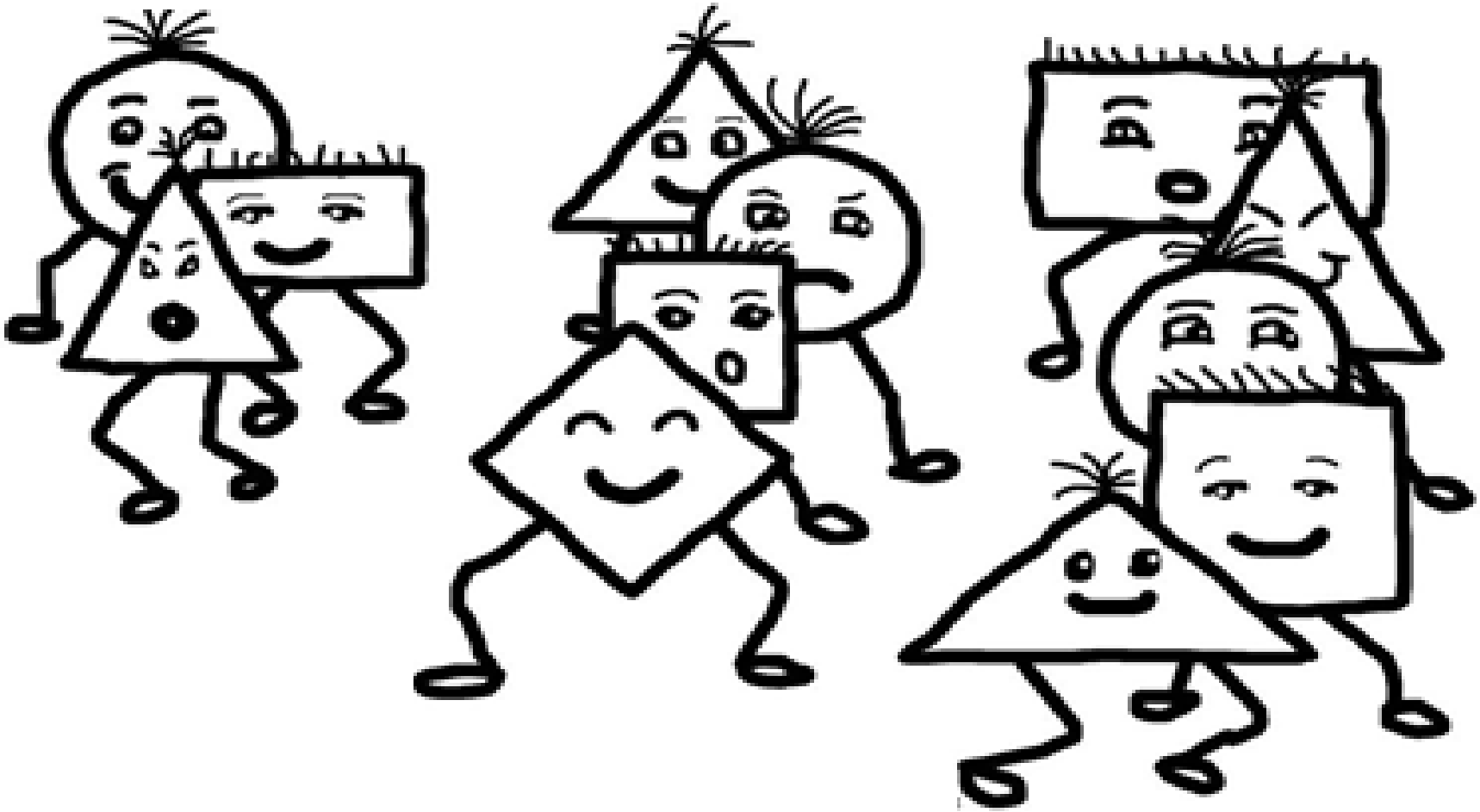

Donne la position du monstre rond
dans chaque rang.

Lamaterdeflo.eklablog.com

ESPACE

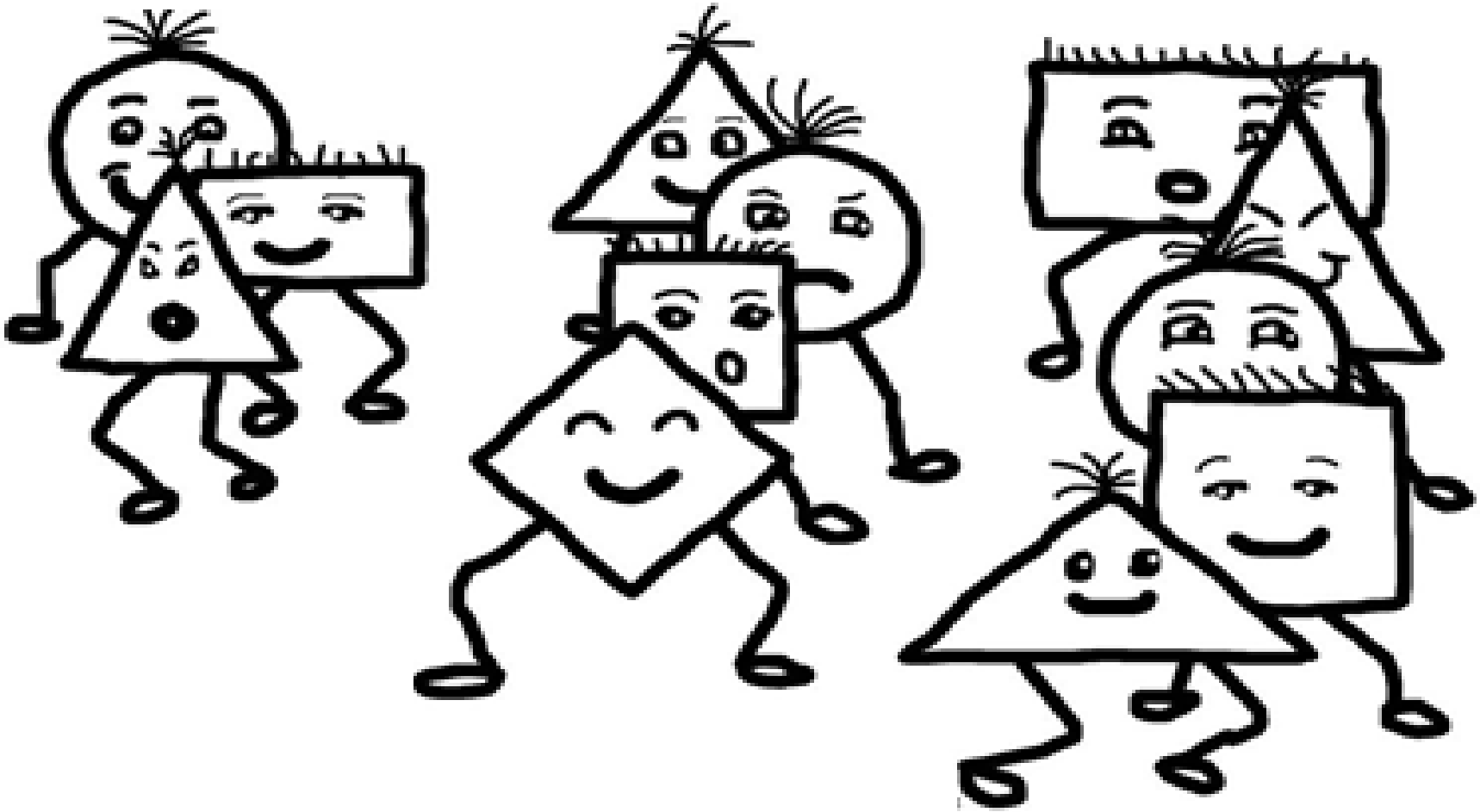

Donne la position du monstre triangle
dans chaque rang.

Lamaterdefio.eklablog.com

ESPACE

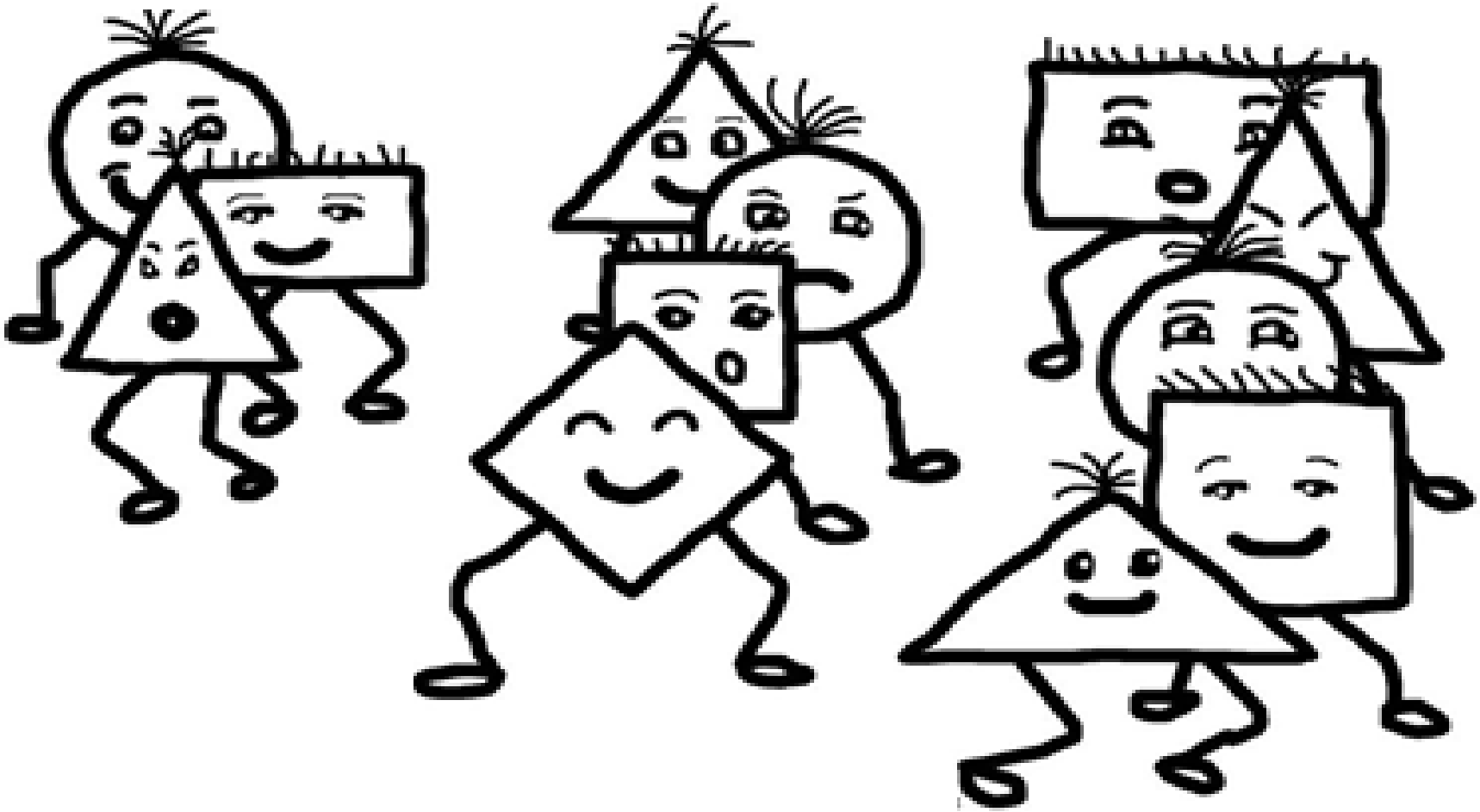

Donne la position du monstre rectangle dans chaque rang.

Lamaterdefio.eklablog.com